Aşağıdaki toplama işlemlerini yapınız

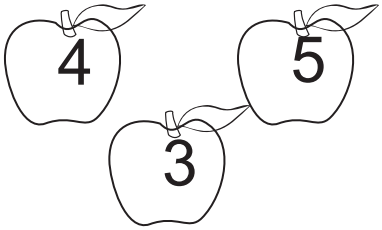

2+1=?

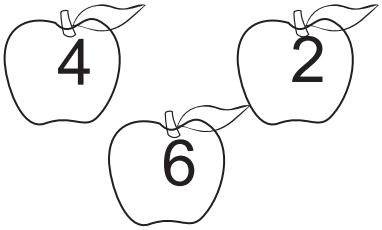

2+2=?

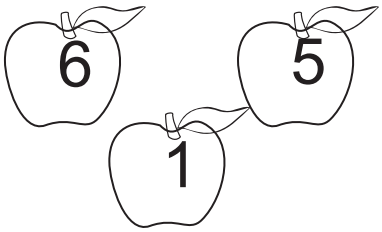

2+3=?

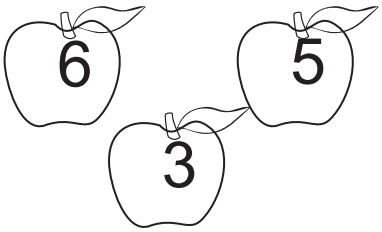

2+4=?

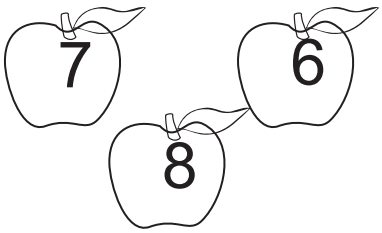

2+5=?

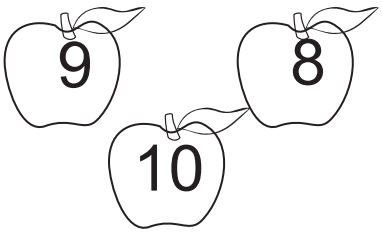

2+6=?

Önder Baki GÜDEN

Aşağıdaki toplama işlemlerini yapınız

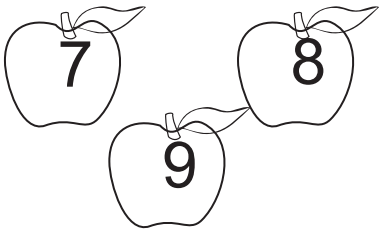

2+7=?

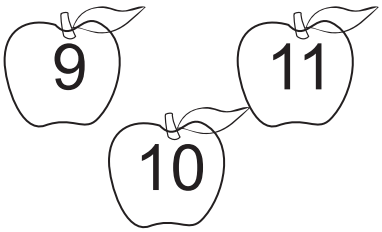

2+8=?

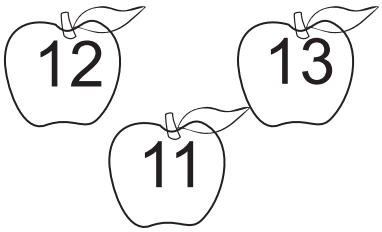

2+9=?

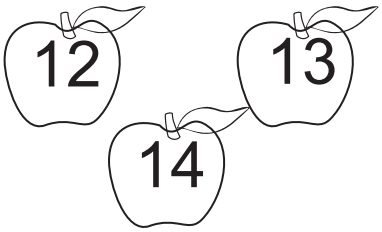

2+10=?

Cevap Anahtarı

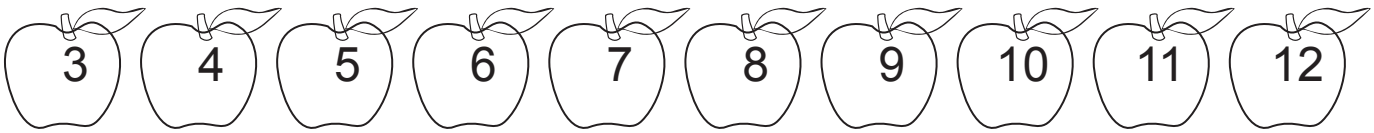

Önder Baki GÜDEN

Aşağıdaki toplama işlemlerini yapınız

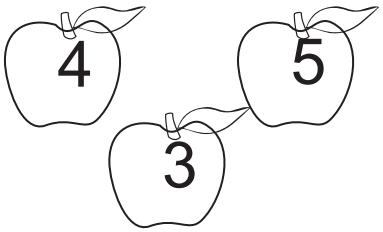

3+1=?

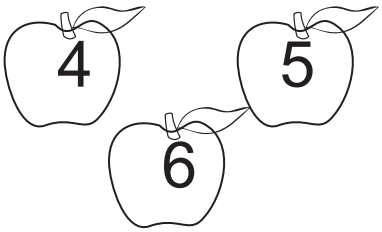

3+2=?

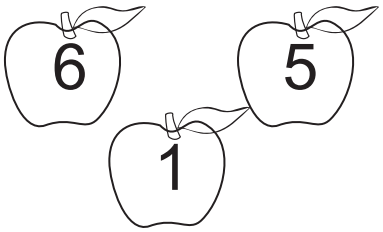

3+3=?

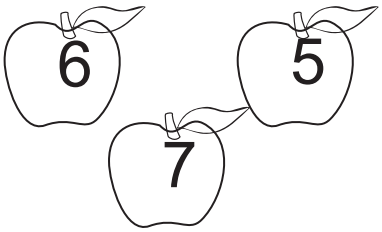

3+4=?

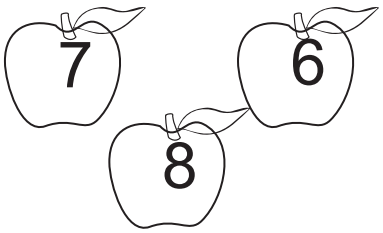

3+5=?

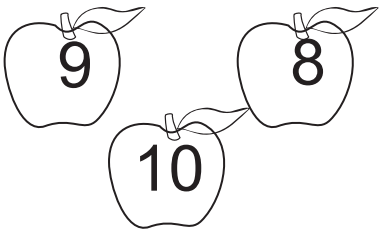

3+6=?

Önder Baki GÜDEN

Aşağıdaki toplama işlemlerini yapınız

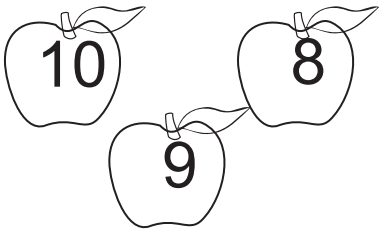

3+7=?

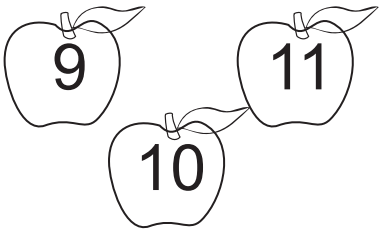

3+8=?

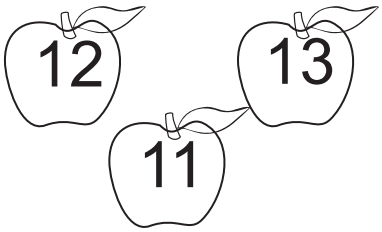

3+9=?

3+10=?

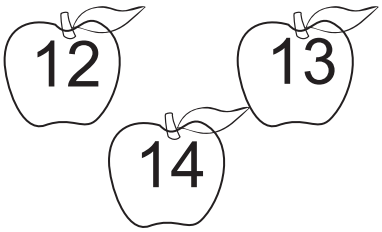

Cevap Anahtarı

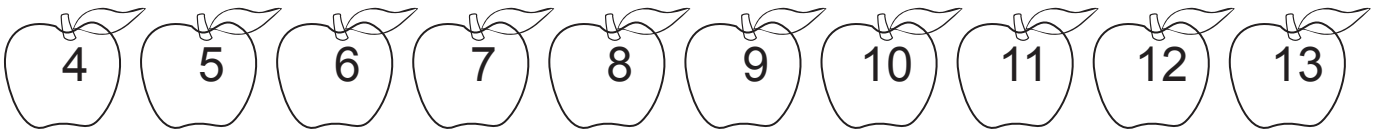

Önder Baki GÜDEN

Aşağıdaki toplama işlemlerini yapınız

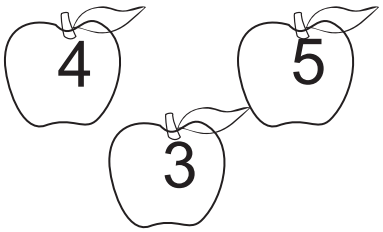

4+1=?

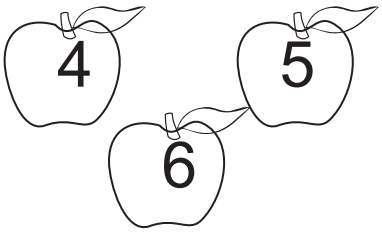

4+2=?

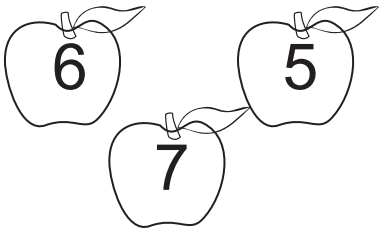

4+3=?

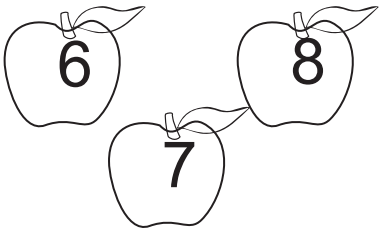

4+4=?

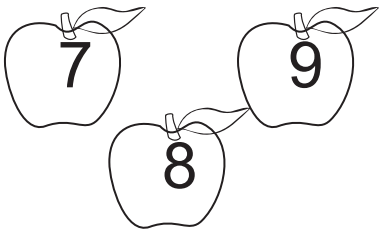

4+5=?

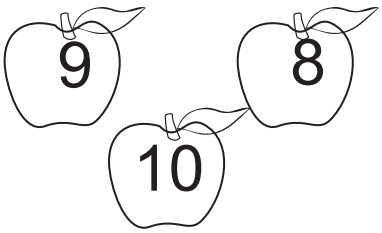

4+6=?

Önder Baki GÜDEN

Aşağıdaki toplama işlemlerini yapınız

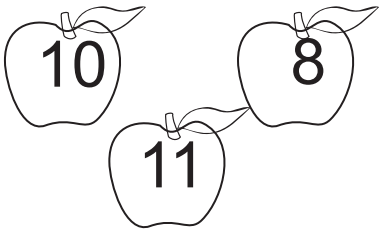

4+7=?

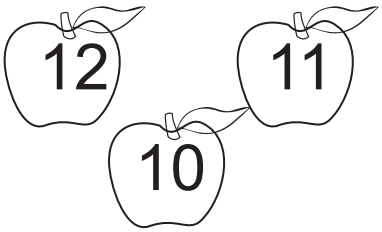

4+8=?

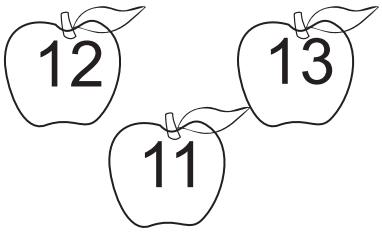

4+9=?

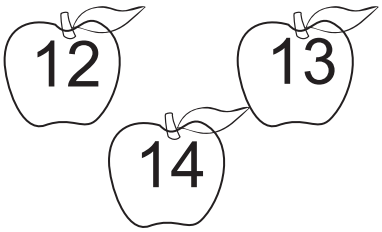

4+10=?

Cevap Anahtarı

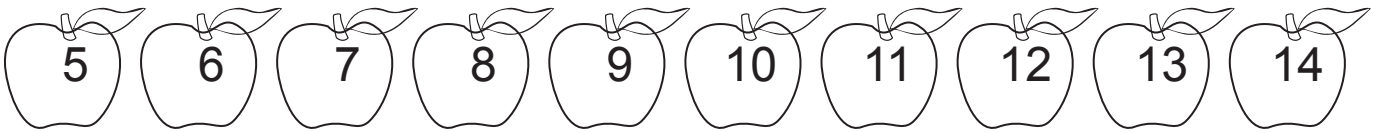

Önder Baki GÜDEN

Aşağıdaki toplama işlemlerini yapınız

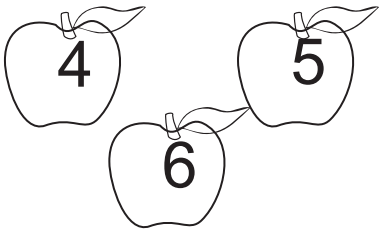

5+1=?

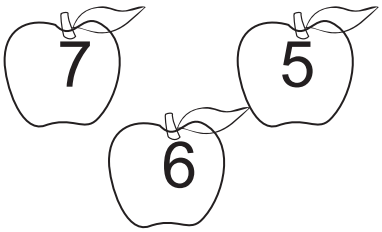

5+2=?

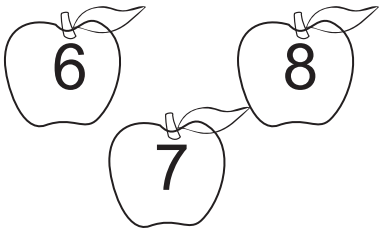

5+3=?

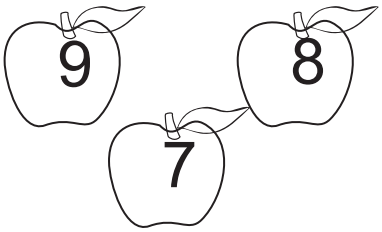

5+4=?

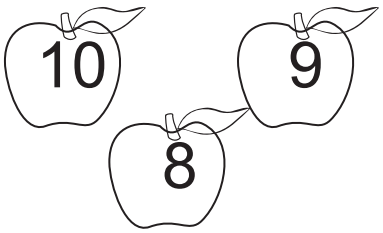

5+5=?

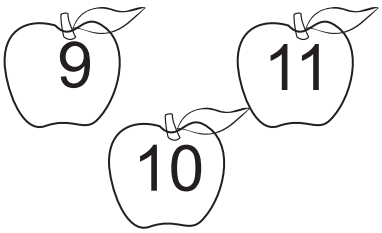

5+6=?

Önder Baki GÜDEN

Aşağıdaki toplama işlemlerini yapınız

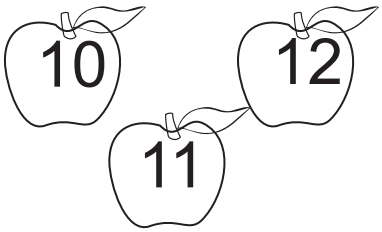

5+7=?

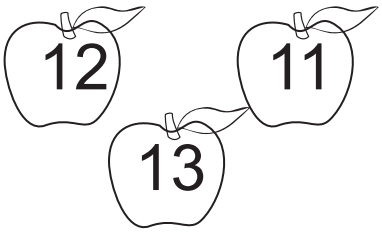

5+8=?

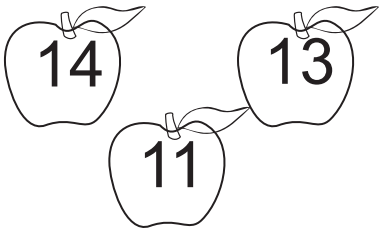

5+9=?

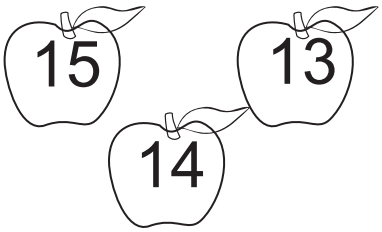

5+10=?

Cevap Anahtarı

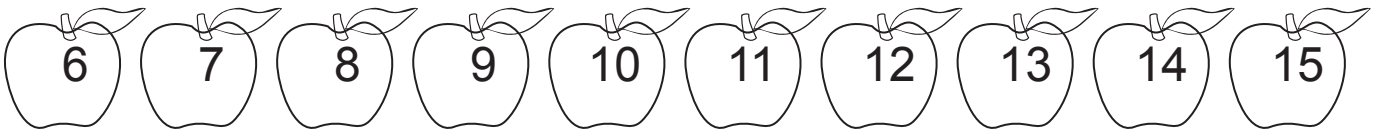

Önder Baki GÜDEN

Aşağıdaki toplama işlemlerini yapınız

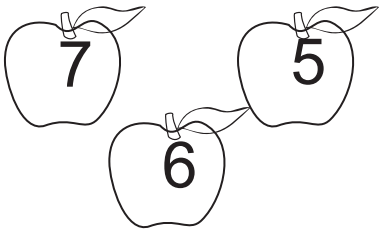

6+1=?

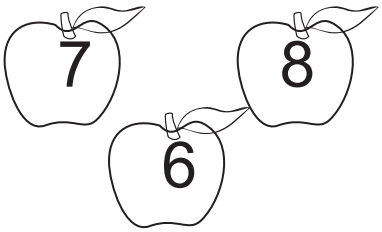

6+2=?

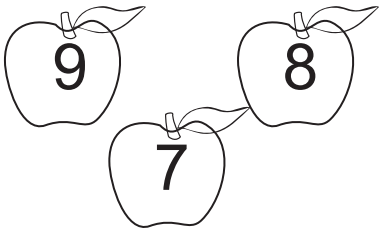

6+3=?

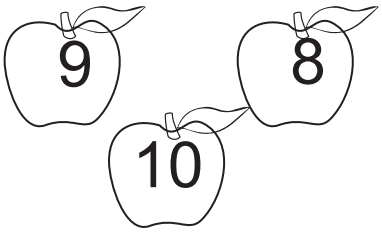

6+4=?

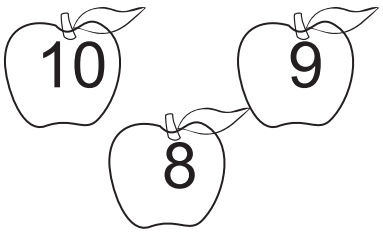

5+5=?

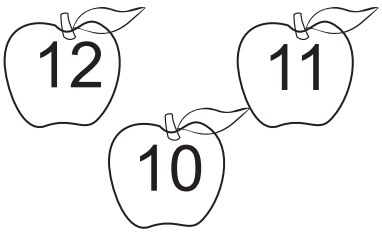

6+6=?

Önder Baki GÜDEN

Aşağıdaki toplama işlemlerini yapınız

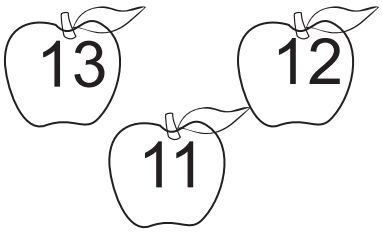

6+7=?

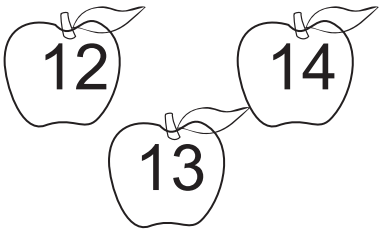

6+8=?

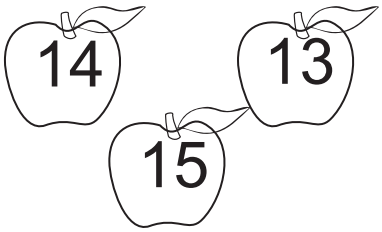

6+9=?

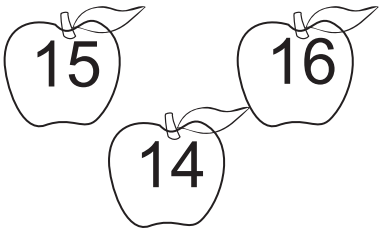

6+10=?

Cevap Anahtarı

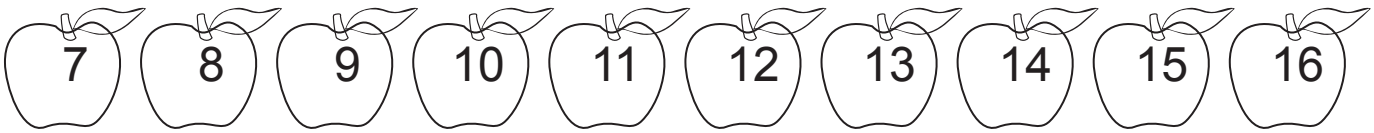

Önder Baki GÜDEN

Aşağıdaki toplama işlemlerini yapınız

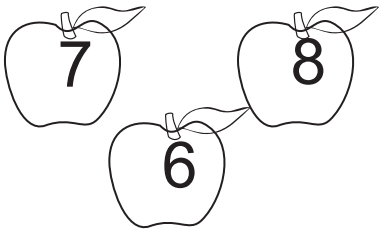

7+1=?

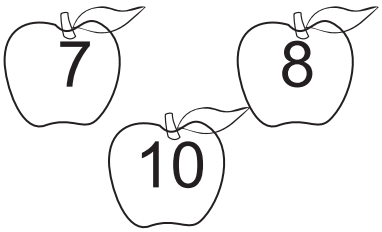

7+2=?

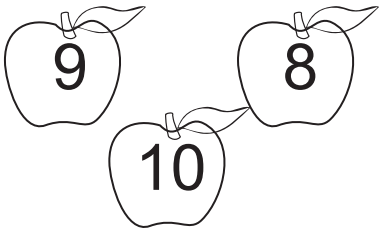

7+3=?

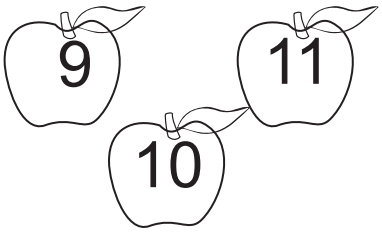

7+4=?

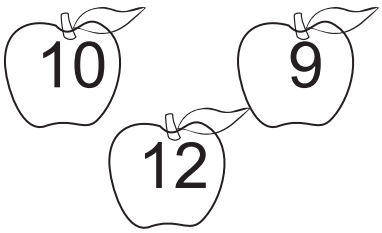

7+5=?

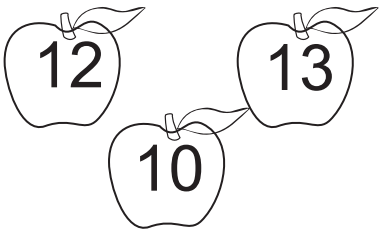

7+6=?

Önder Baki GÜDEN

Aşağıdaki toplama işlemlerini yapınız

7+7=?

13 12 14

7+8=?

15 14 13

7+9=?

14 16 15

7+10=?

15 16 17

Cevap Anahtarı

8 9 10 11 12 13 14 15 16 17

Önder Baki GÜDEN

Aşağıdaki toplama işlemlerini yapınız

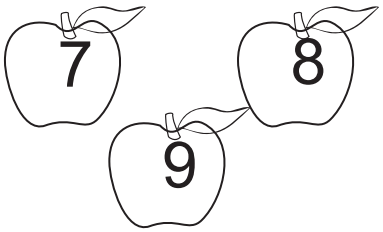

8+1=?

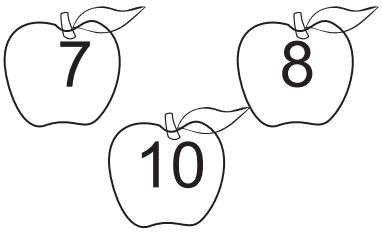

8+2=?

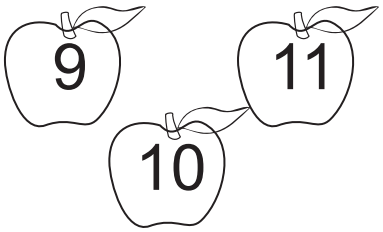

8+3=?

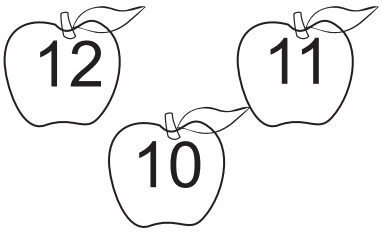

8+4=?

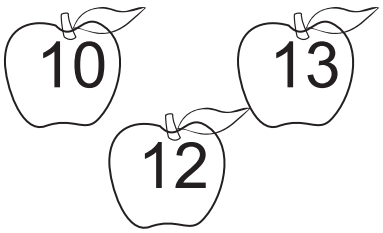

8+5=?

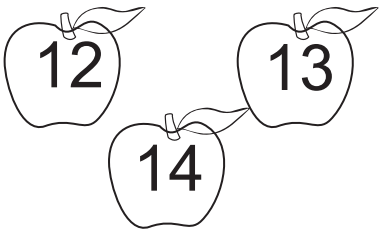

8+6=?

Önder Baki GÜDEN

Aşağıdaki toplama işlemlerini yapınız

8+7=?

13 16 14

8+8=?

15 14 16

8+9=?

17 16 15

8+10=?

15 18 17

Cevap Anahtarı

9 10 11 12 13 14 15 16 17 18

Önder Baki GÜDEN

Aşağıdaki toplama işlemlerini yapınız

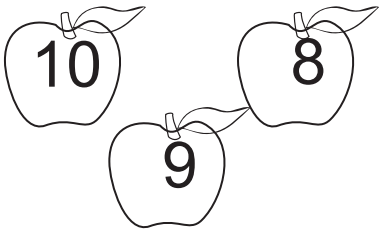

9+1=?

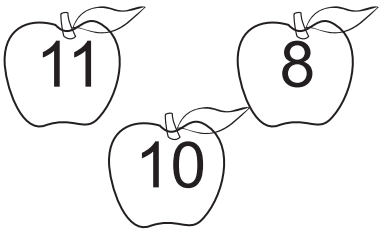

9+2=?

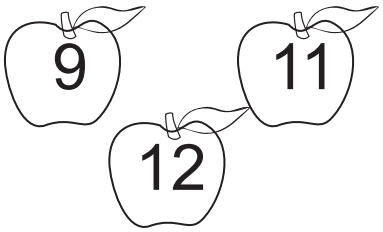

9+3=?

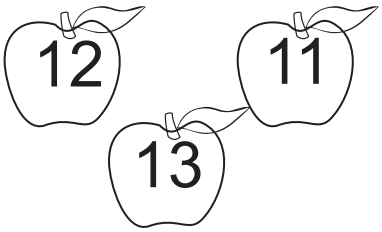

9+4=?

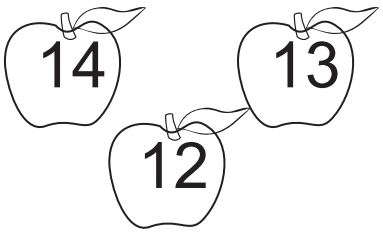

9+5=?

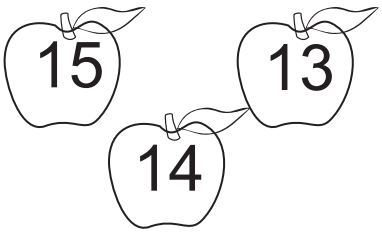

9+6=?

Önder Baki GÜDEN

Aşağıdaki toplama işlemlerini yapınız

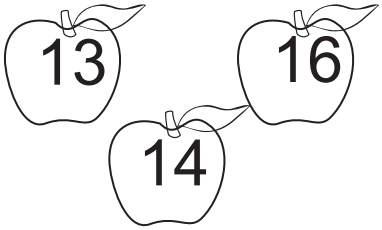

9+7=?

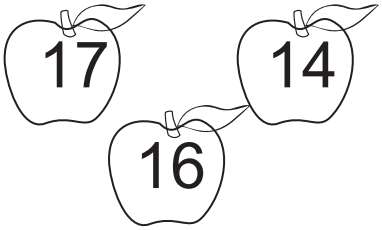

9+8=?

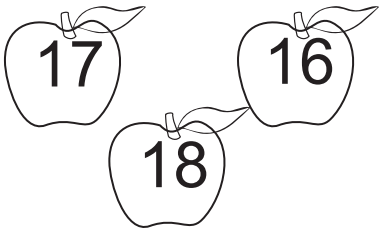

9+9=?

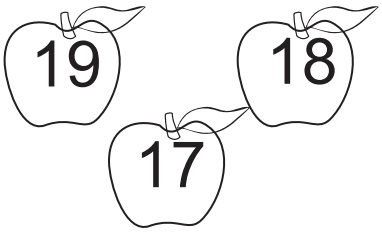

9+10=?

Cevap Anahtarı

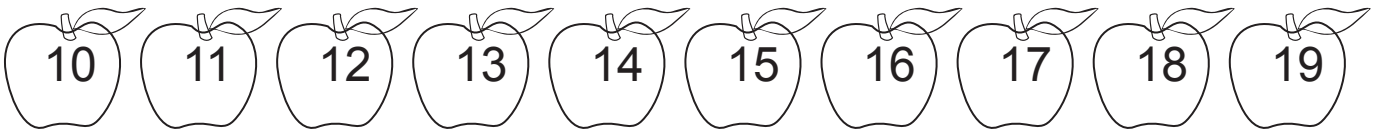

Önder Baki GÜDEN