DERECİK İLKOKULU 1.SINIFLAR MATEMATİK ETKİNLİĞİ

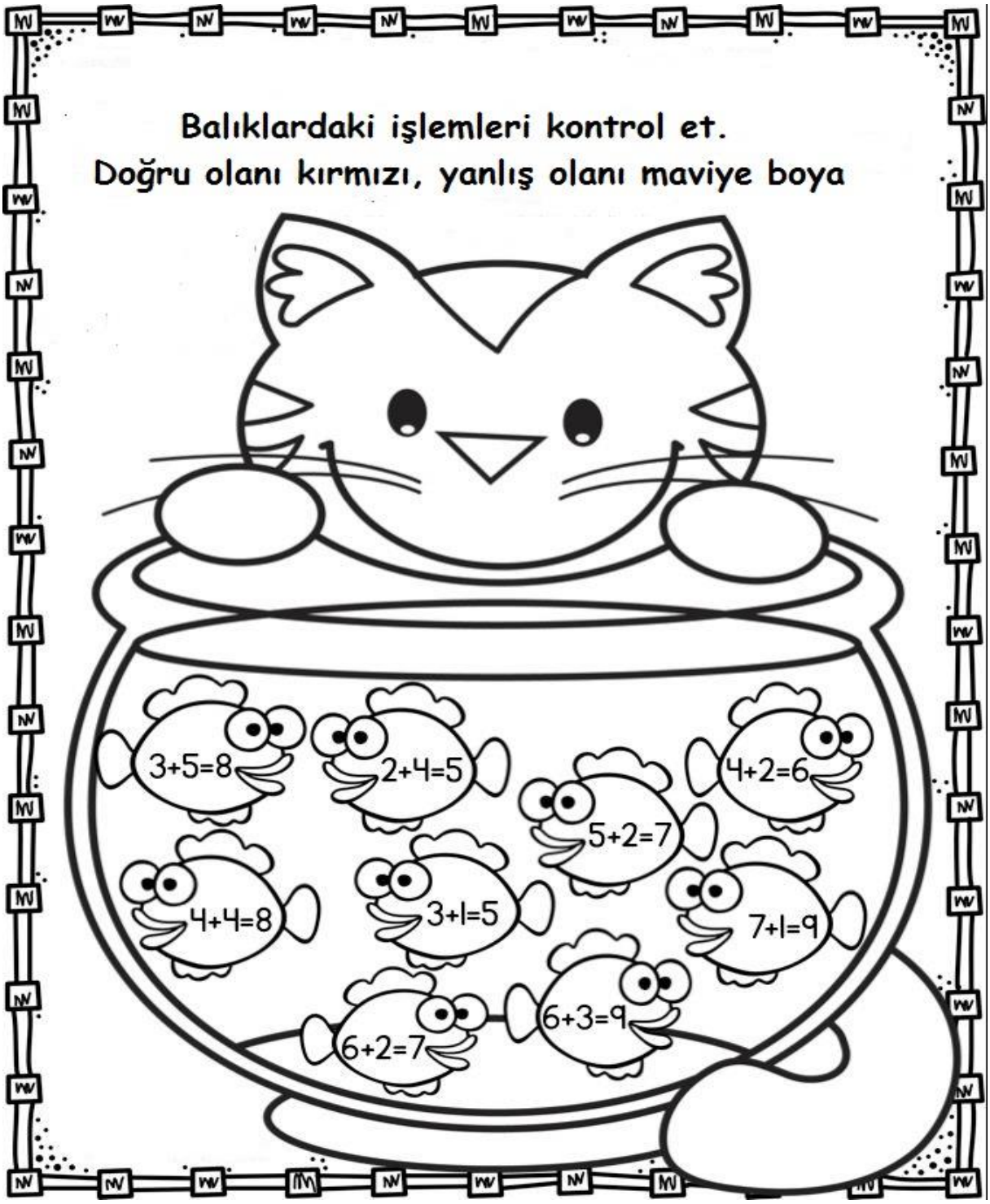

1-Akvanyumda 5 balık var. 6 balık daha gelirse kaç balık olur?

2-Akvanyumda 7 balık var.3 balık daha gelirse kaç balık olur?

ONLUK BİRLİK

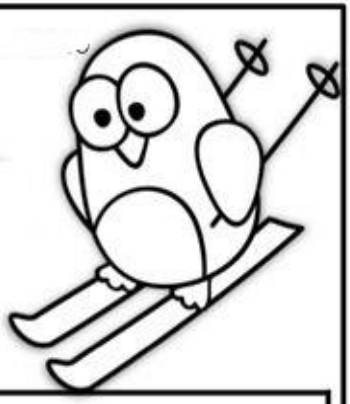

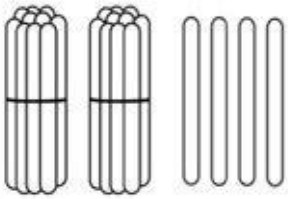 ...onluk .....birlik	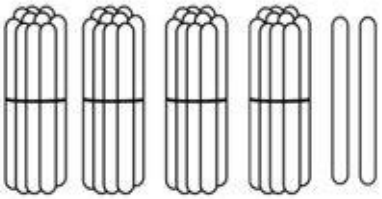 ...onluk .....birlik	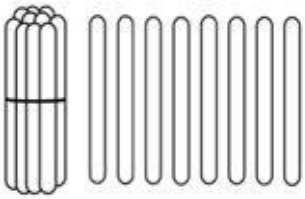 ...onluk .....birlik .....
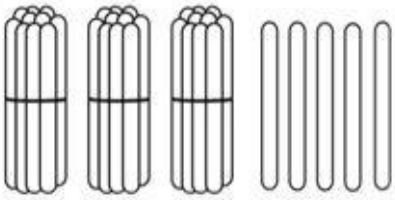 ...onluk .....birlik	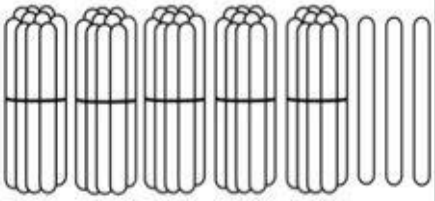 ...onluk .....birlik	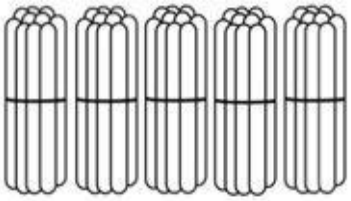 ...onluk .....birlik .....
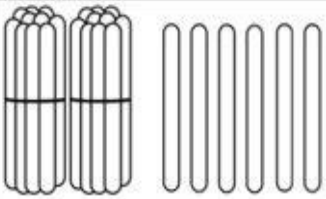 ...onluk .....birlik	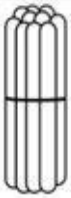 ...onluk .....birlik	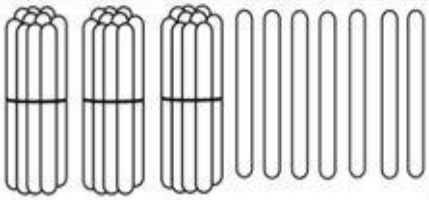 ...onluk .....birlik .....

Gülten ÖZTÜRK