ADALET İLKOKULU 2/C SINIFI MATEMATİK ÇALIŞMA SAYFASI

1) Aşağıdaki sayıları örnekteki gibi önce basamaklarına ayırınız. Sonra da abaküste gösteriniz.

Örnek :

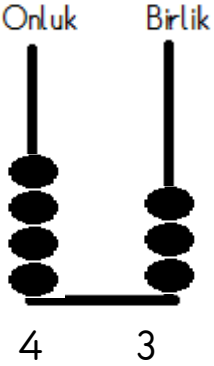

4 3

Birler basamağı

Onlar basamağı

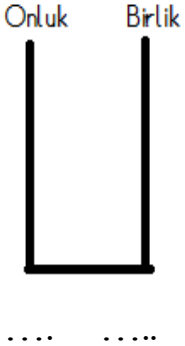

2 8

..... basamağı

..... basamağı

....

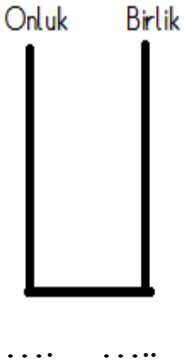

5 2

..... basamağı

..... basamağı

....

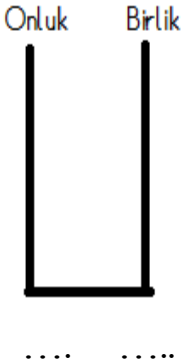

6 1

..... basamağı

..... basamağı

....

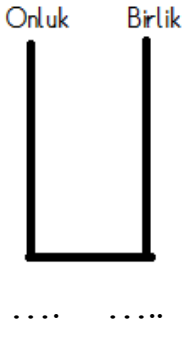

7 3

..... basamağı

..... basamağı

....

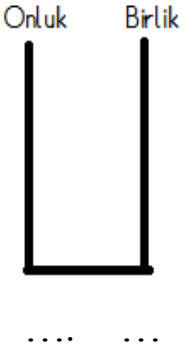

5 9

..... basamağı

..... basamağı

....

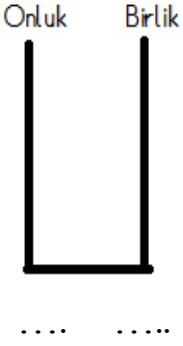

3 2

..... basamağı

..... basamağı

....

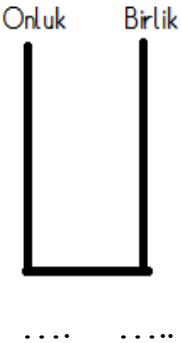

2 8

..... basamağı

..... basamağı

....

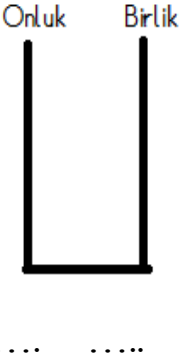

9 3

..... basamağı

..... basamağı

....

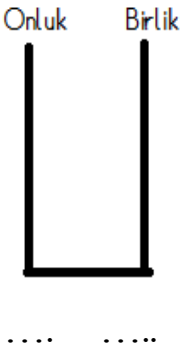

6 0

..... basamağı

..... basamağı

....

2) Aşağıda abaküslerde belirtilen sayıları rakamla ve yazı ile yazınız.

Onluk Birlik 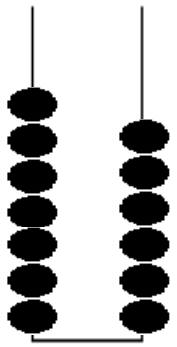 7 6 (yetmiş altı)	Onluk Birlik 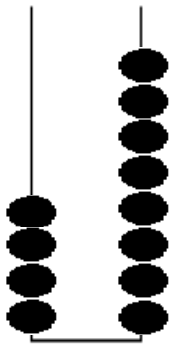 ….. ….. (…….. ……..)	Onluk Birlik 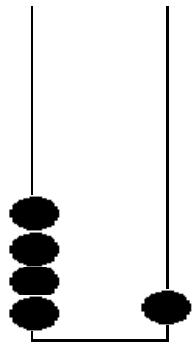 ….. ….. (…….. ……..)
Onluk Birlik 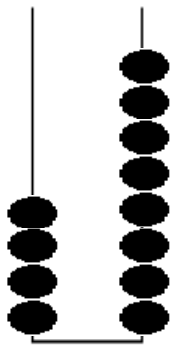 ….. ….. (…….. ……..)	Onluk Birlik 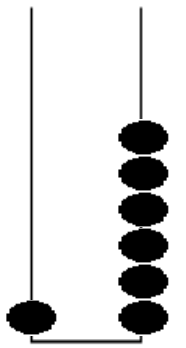 ….. ….. (…….. ……..)	Onluk Birlik 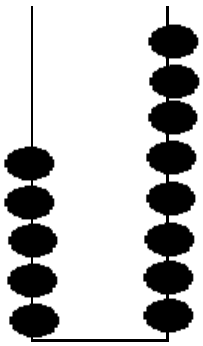 ….. ….. (…….. ……..)
Onluk Birlik 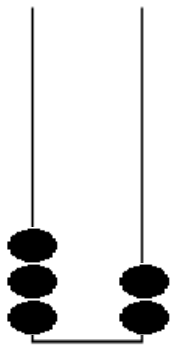 …. ….. (…… ……)	Onluk Birlik 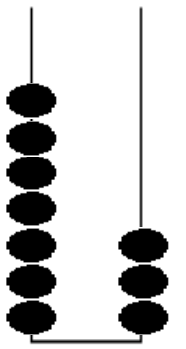 ….. ….. (…….. ……..)	Onluk Birlik 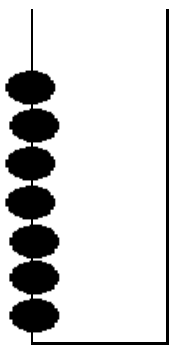 ….. ….. (…….. ……..)