TOPLAMI ON OLAN SAYILAR

Aşağıdaki şekillerden yararlanıp toplamları 10 olan sayı ikililerini bulunuz.

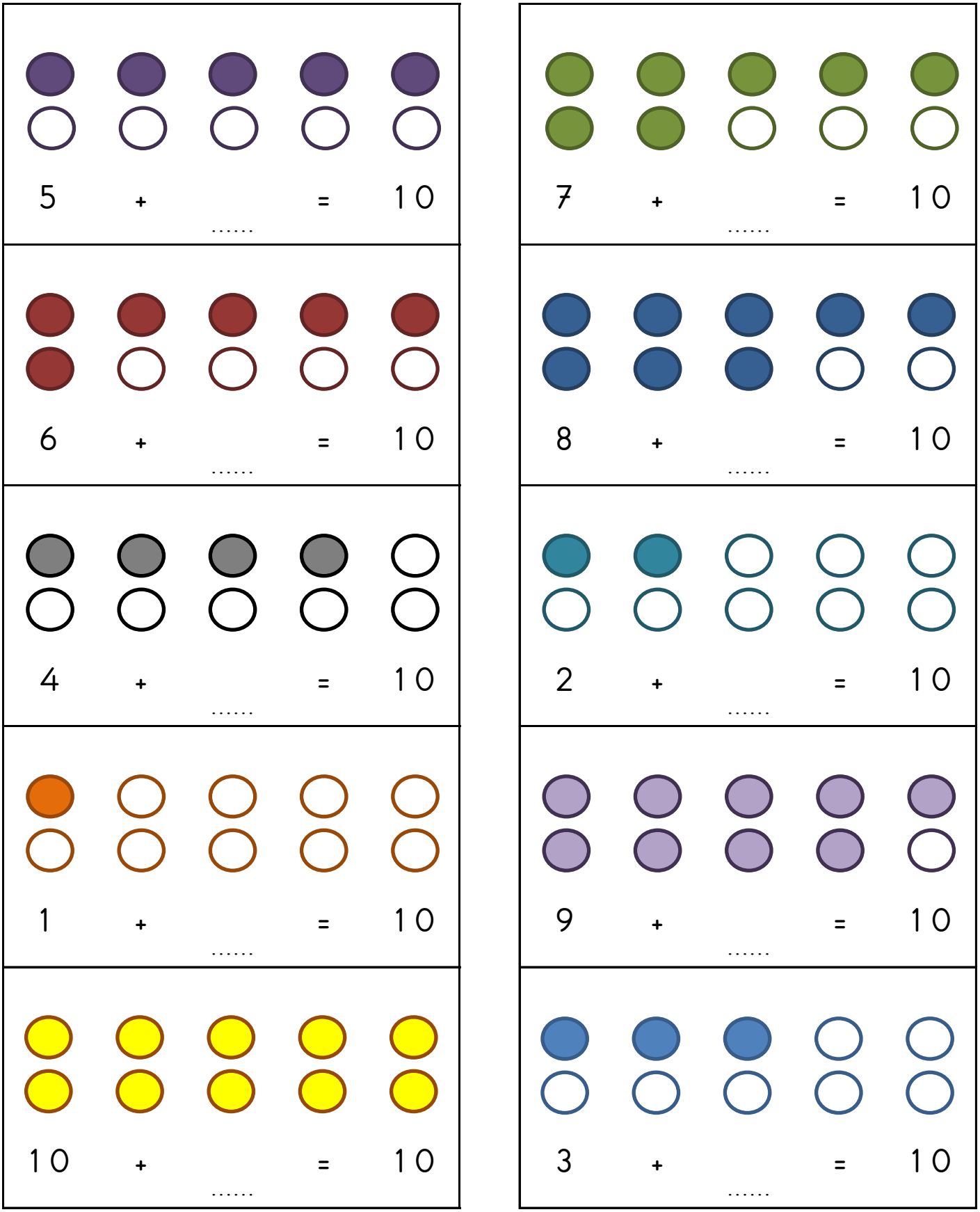

Birbirini 1 0'a tamamlayan sayıları bire bir eşleştiriniz.

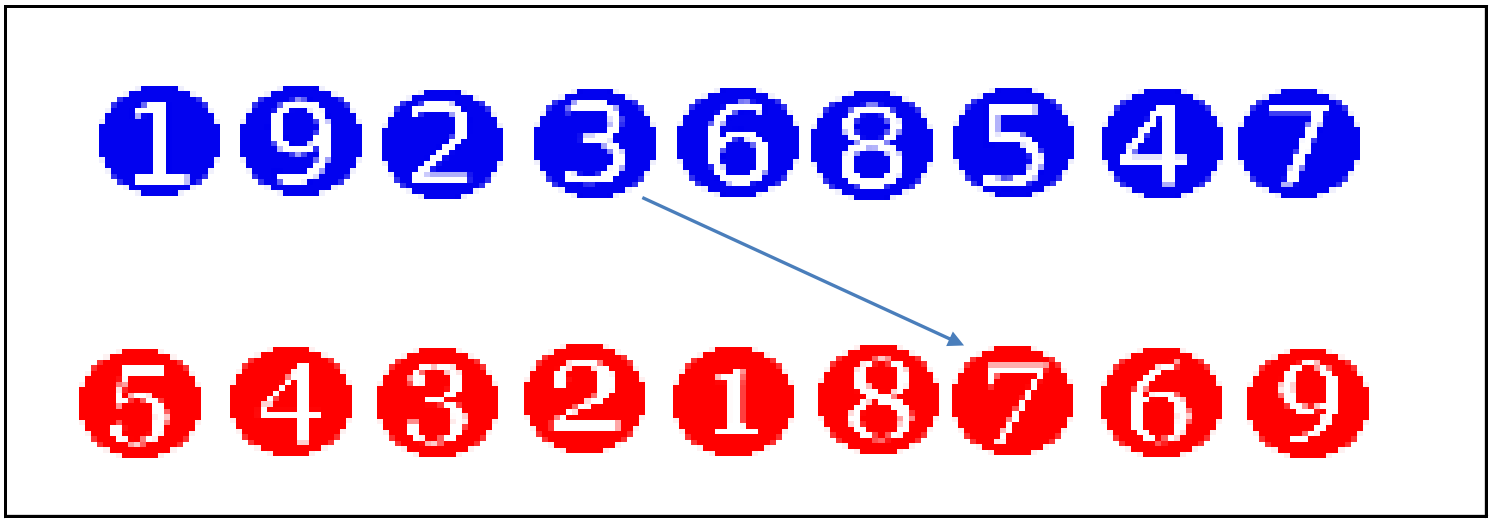

Toplamları 1 0 olan işlemler

1	+	☐	=	1 0
3	+	☐	=	1 0
7	+	☐	=	1 0
0	+	☐	=	1 0
8	+	☐	=	1 0

4	+	☐	=	1 0
6	+	☐	=	1 0
9	+	☐	=	1 0
2	+	☐	=	1 0
5	+	☐	=	1 0

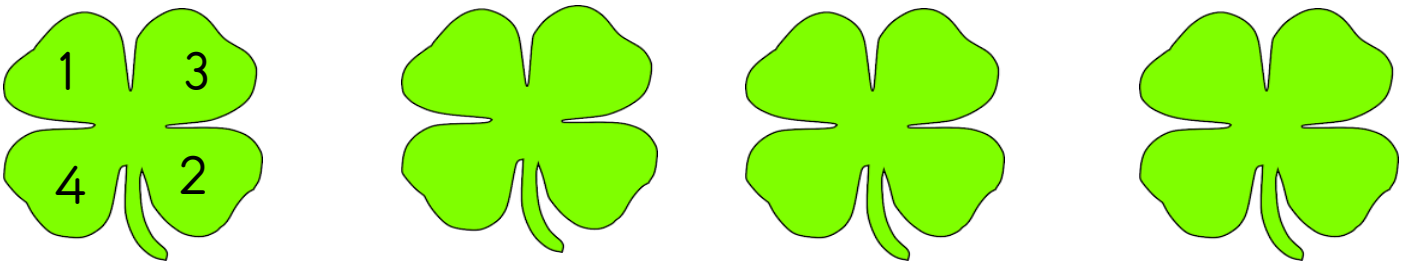

Toplamları 1 0 olan dörder sayı yazınız.