MATEMATİK

Adı:..... Soyadı:.....

Numarası: ..... Sınıfı:..... Tarih: ...../...../.....

SAAT

ETKİNLİK: Belirtilen saatleri model üzerinde gösteriniz.

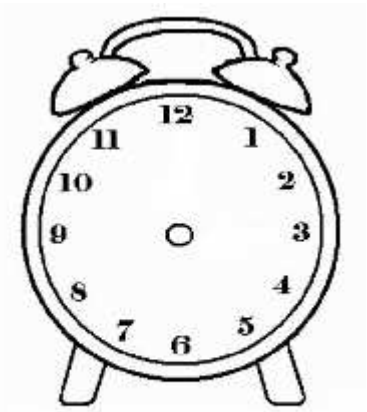

08:00

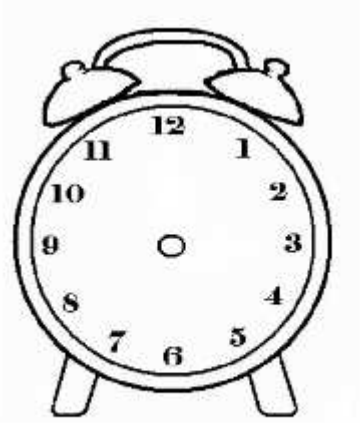

03:00

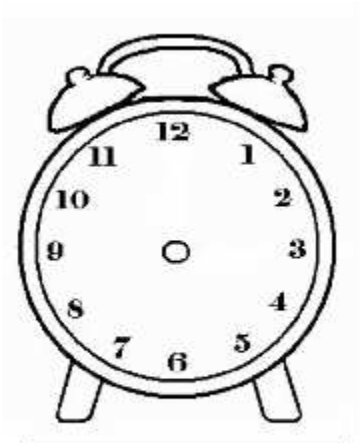

10:00

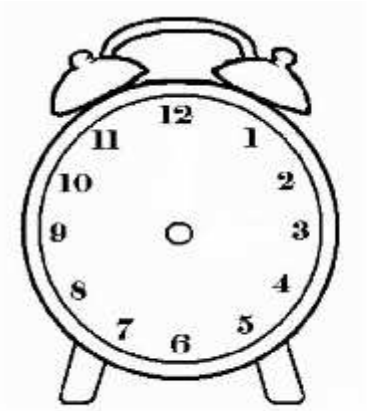

05:00

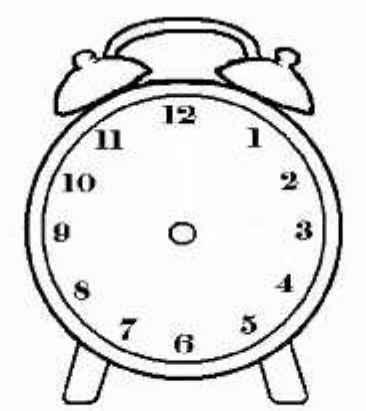

12:00

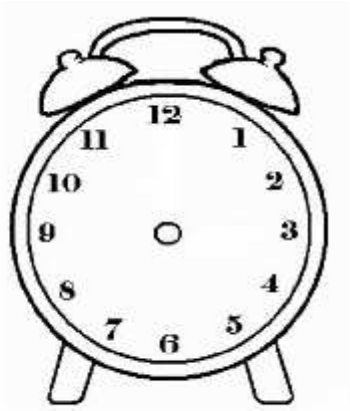

07:00

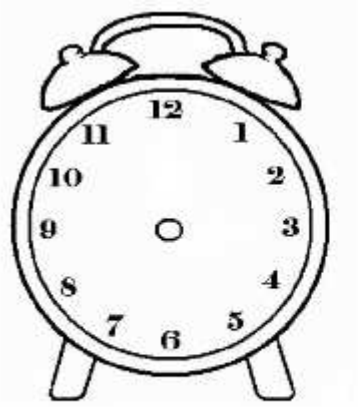

02:00

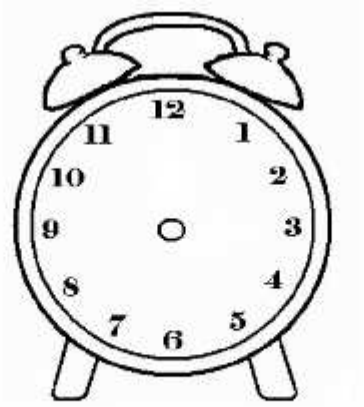

09:00

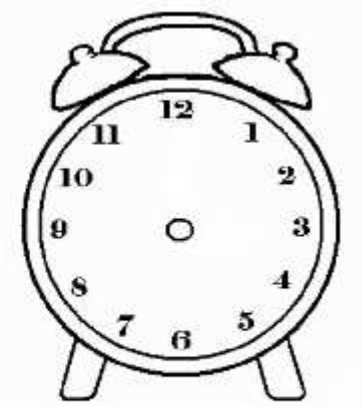

04:00

ETKİNLİK: Aşağıda verilen saatlerin okunuşlarını yazınız.

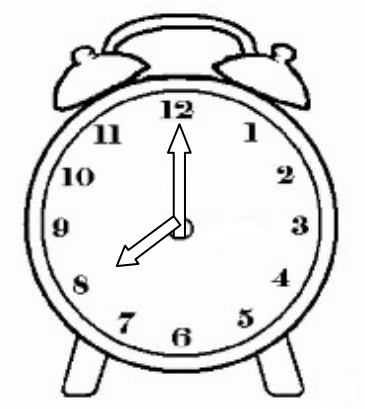

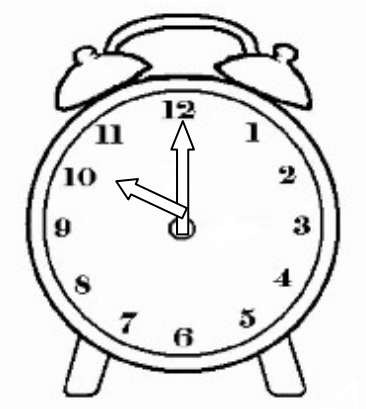

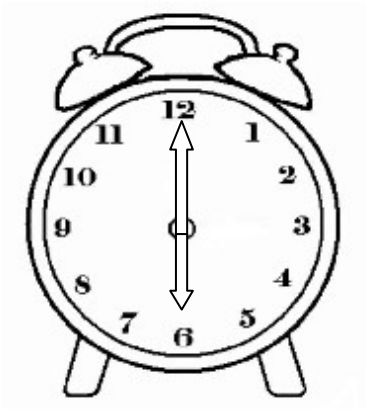

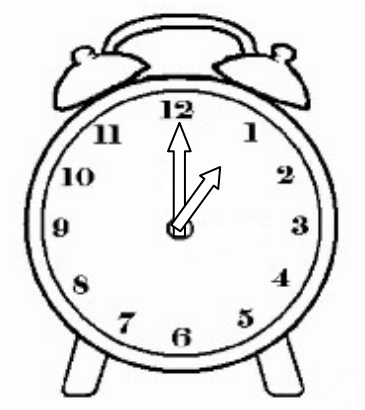

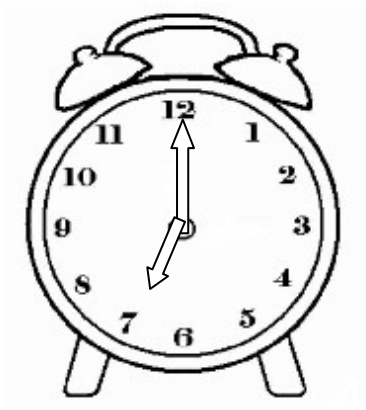

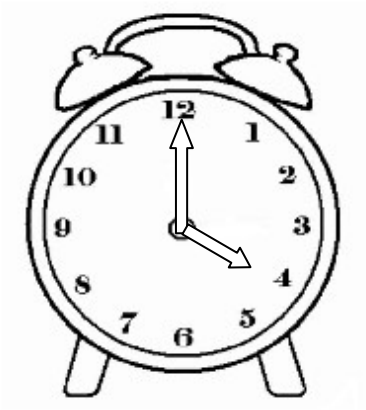

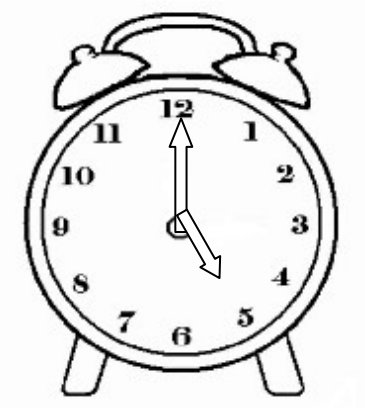

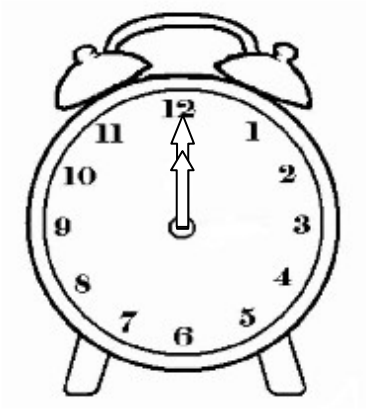

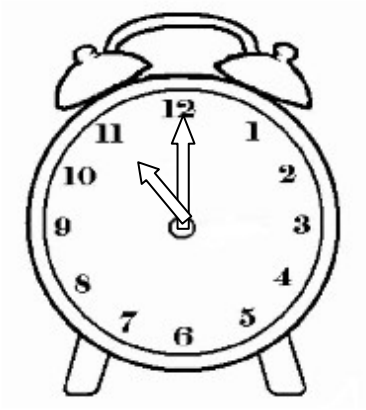

ETKİNLİK: Aşağıdaki saat modelini tamamlayınız.

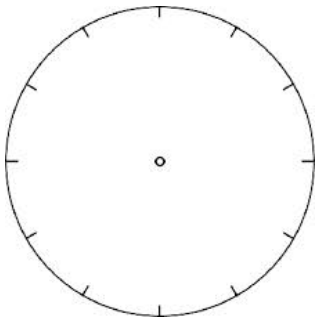