Subtraction

9-2=

8-3=

7-5=

9-5=

6-4=

8-5=

9-7=

7-4=

8-6=

6-2=

7-2=

9-6=

9-4=

8-4=