ADI – SOYADI: ……

2.SINIF MATEMATİK "TARTMA" ÇALIŞMA ETKİNLİĞİ

A - Aşağıdakilerden kilogramla ölçülerek satılan ürünleri işaretleyin.

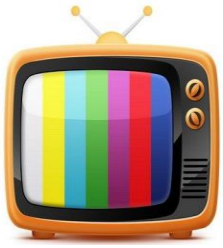	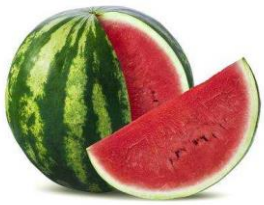	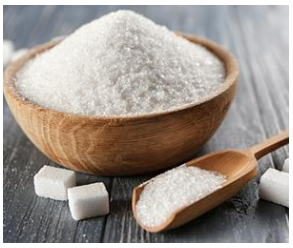	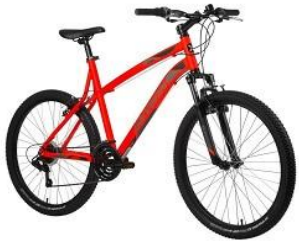
◯	◯	◯	◯
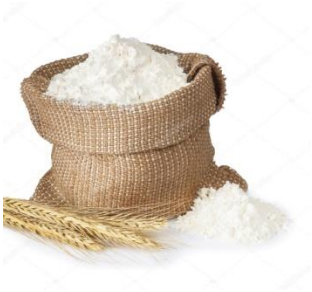	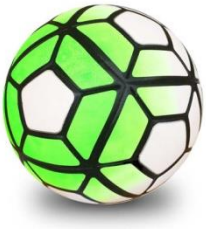	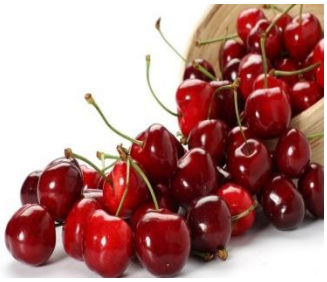	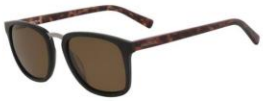
◯	◯	◯	◯
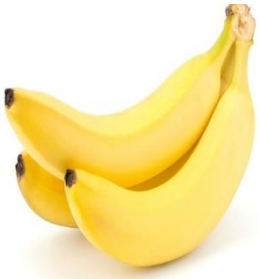	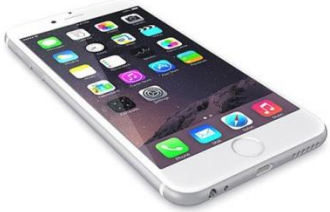	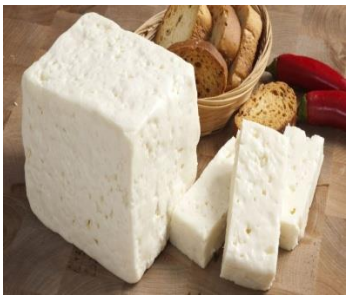	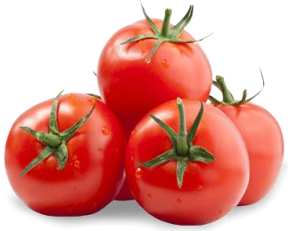
◯	◯	◯	◯
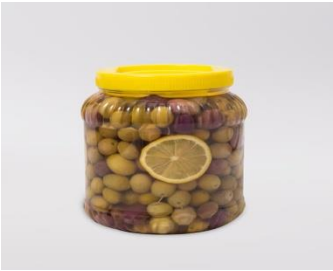	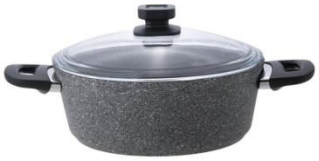	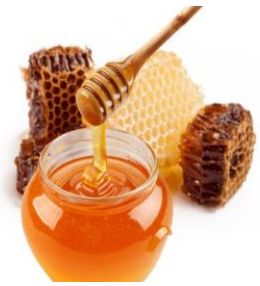	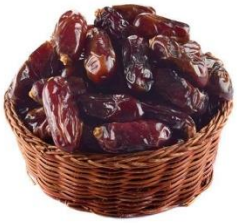
◯	◯	◯	◯

B – Aşağıdaki terazilerde tartılan ürünlerin kaç kilogram geldiklerini altlarına yazın.

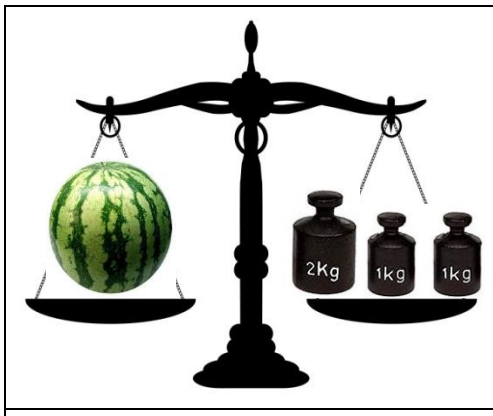	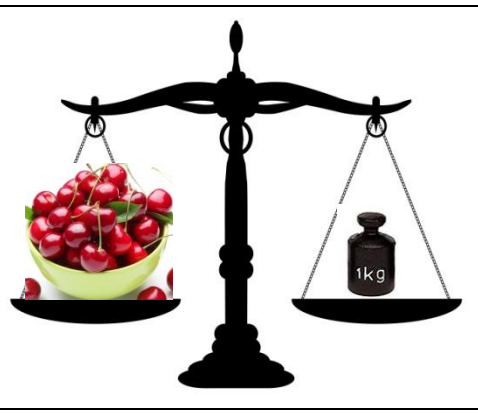	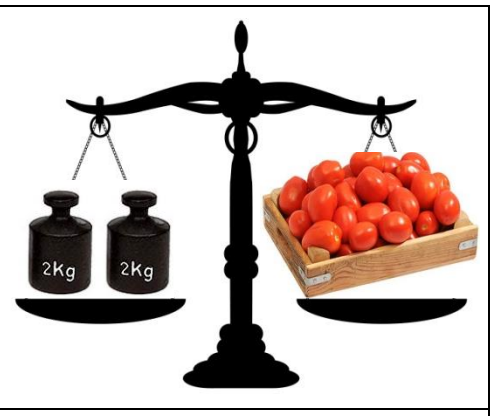
…… kg	…… kg	…… kg

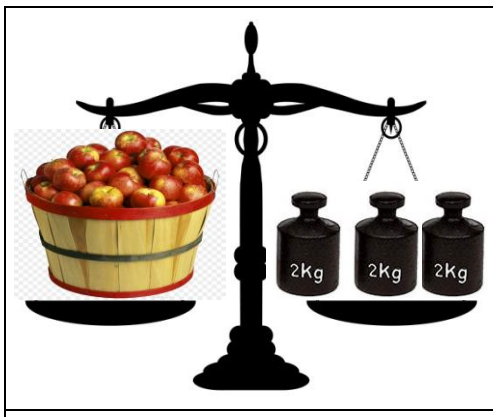	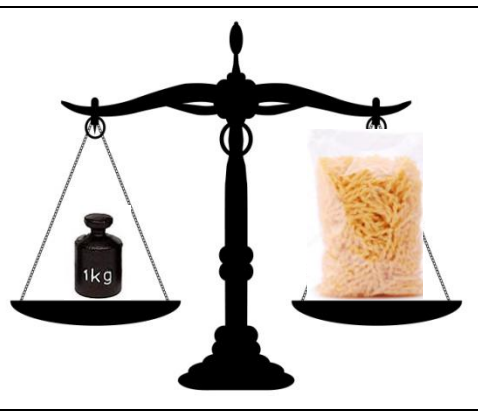	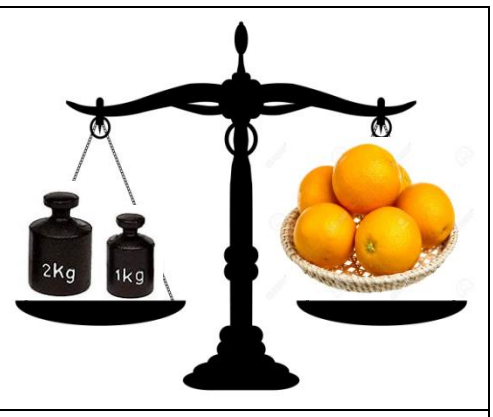
…… kg	…… kg	…… kg

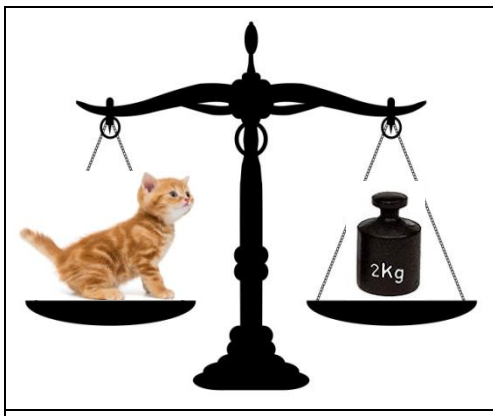	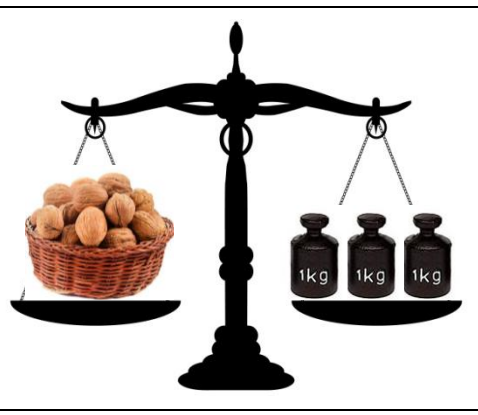	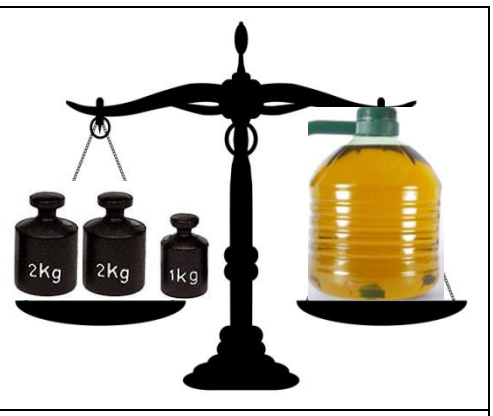
…… kg	…… kg	…… kg

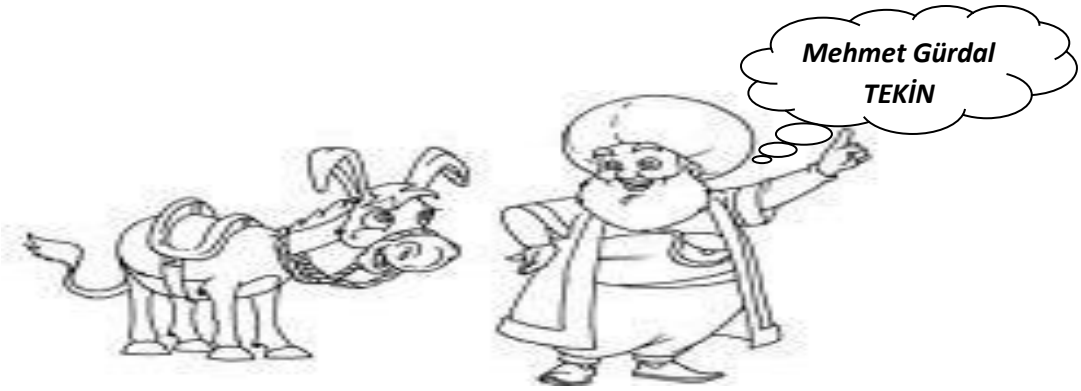