ADI – SOYADI: …… …… / …… / 20……

3.SINIF MATEMATİK "SAATLERİ OKUYORUM" ÇALIŞMA ETKİNLİĞİ

A – Aşağıdaki saatlerin okunuşlarını "geçiyor" olarak yazınız.

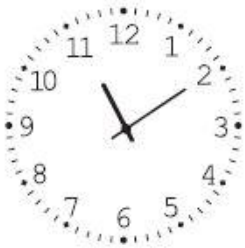	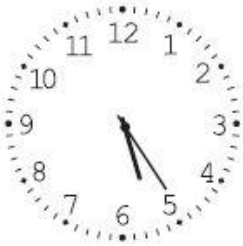	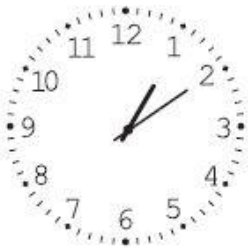	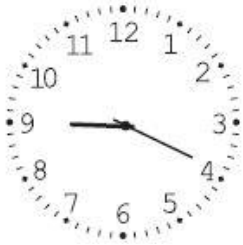

B – Aşağıdaki saatlerin okunuşlarını "var" olarak yazınız.

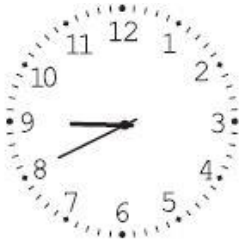	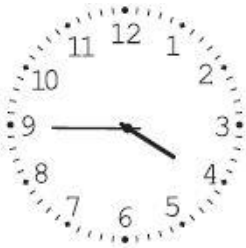	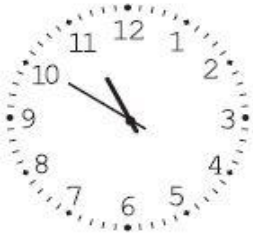	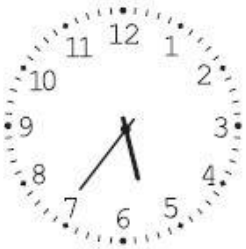

C – Aşağıdaki saatlerin okunuşlarını "buçuk, çeyrek" ifadelerini kullanarak yazınız.

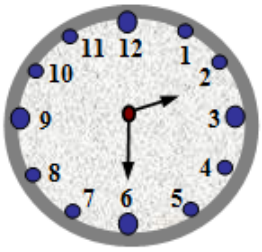	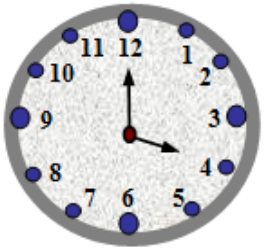	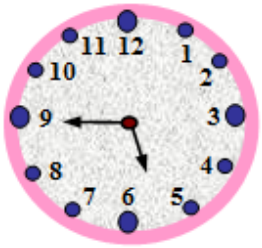	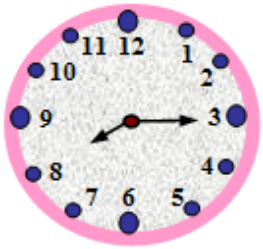

D – Aşağıdaki verilen saatlerin okunuşlarını yazarak "tam saat" belirteni işaretleyin.

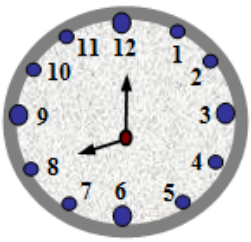	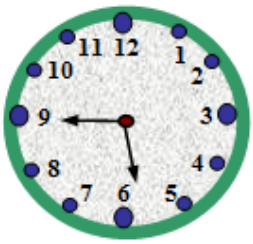	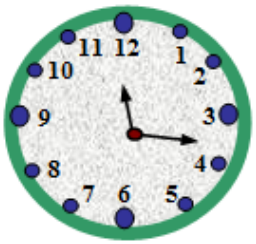	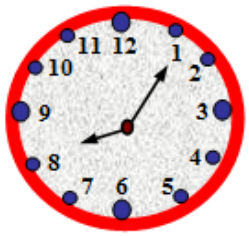

E – Aşağıda verilen saatlerin okunuşlarını <u>öğleden önce</u> ve <u>öğleden sonra</u> olacak şekilde altlarına yazınız.

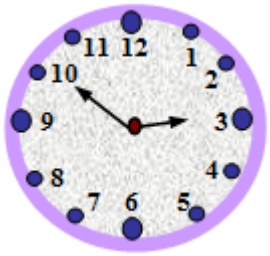	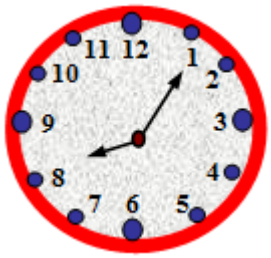	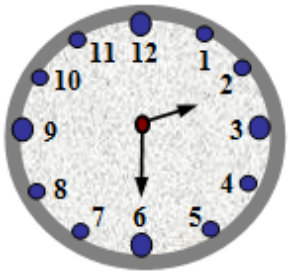
Öğleden önce: 02.50	Öğleden önce:	Öğleden önce:
Öğleden sonra: 14.50	Öğleden sonra:	Öğleden sonra:

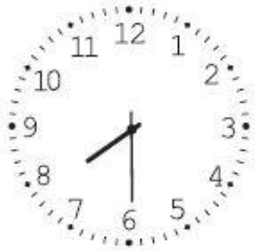	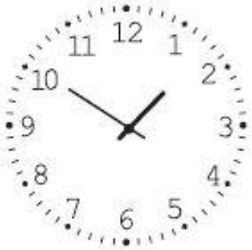	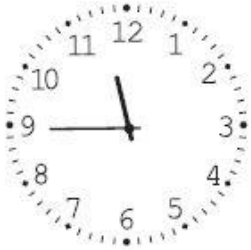
Öğleden önce:	Öğleden önce:	Öğleden önce:
Öğleden sonra:	Öğleden sonra:	Öğleden sonra:

F – Aşağıda verilen analog saatlerle, dijital saatleri eşleştirin.

A	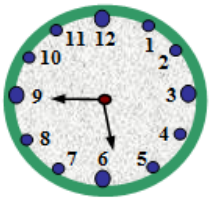		19.30	**E**	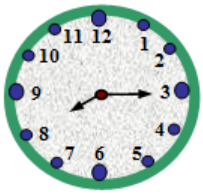		02.30
B	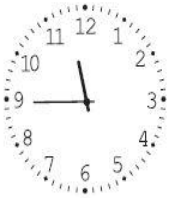		05.45	**F**	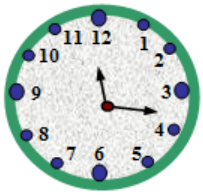		16.00
C	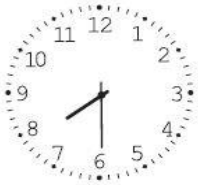		14.50	**G**	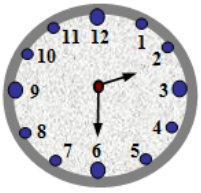		11.18
D	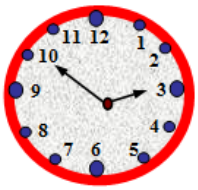		11.45	**H**	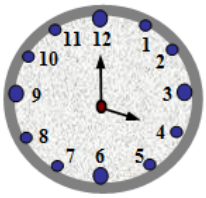		20.15

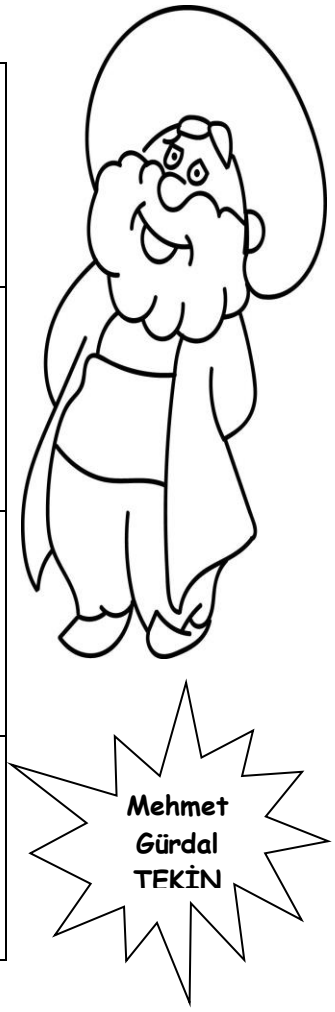