2. SINIF
MATEMATİK
ONLUK VE BİRLİK - 2

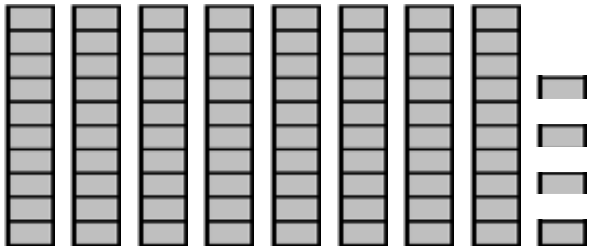

Aşağıdaki onluk ve birlik bloklara karşılık gelen sayıları yazınız. Sayıları onluk ve birliklerine ayırınız.

Sayı: .....

..... Onluk ..... Birlik

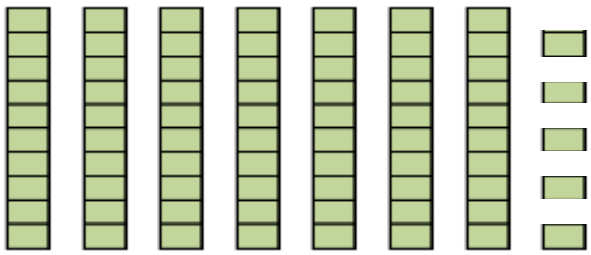

Sayı: .....

..... Onluk ..... Birlik

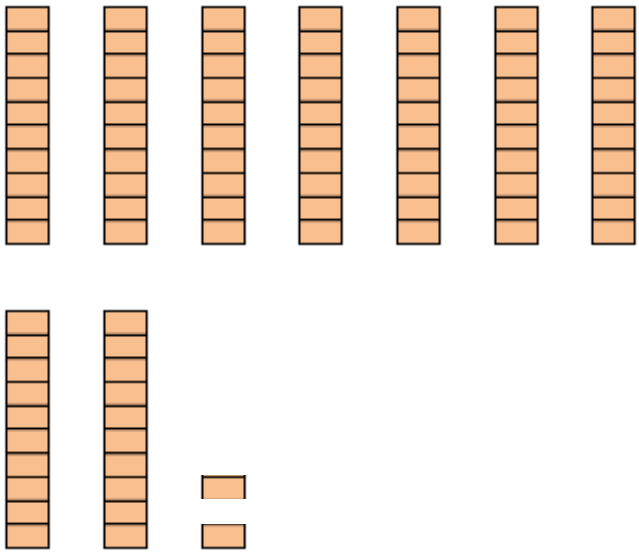

Sayı: .....

..... Onluk ..... Birlik

Serkan Taburoğlu

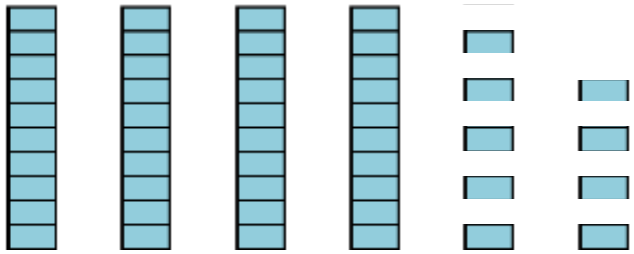

Sayı: .....

..... Onluk ..... Birlik

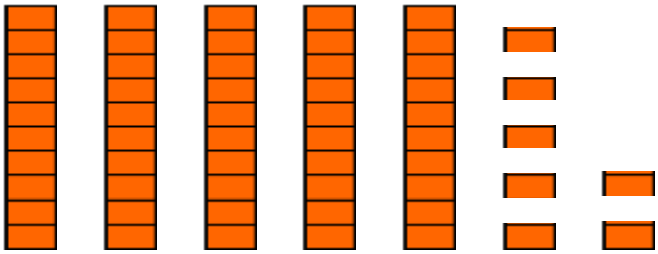

Sayı: .....

..... Onluk ..... Birlik

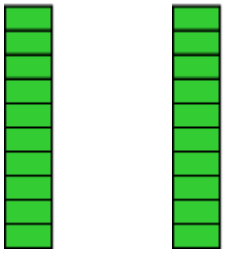

Sayı: .....

..... Onluk ..... Birlik

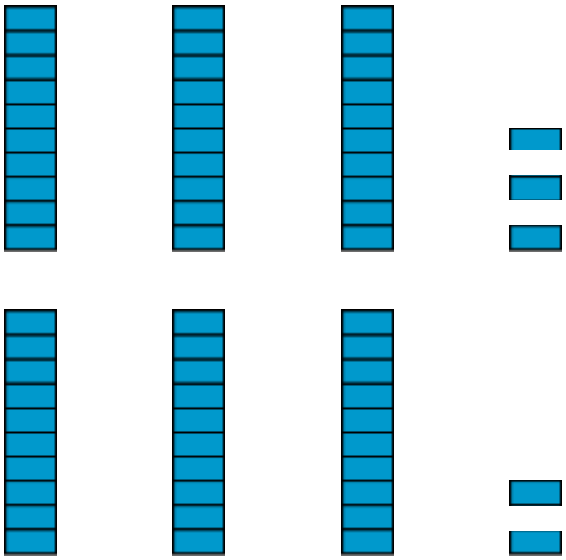

Sayı: .....

..... Onluk ..... Birlik

Serkan Taburoğlu