ÖRÜNTÜLER

1 .****

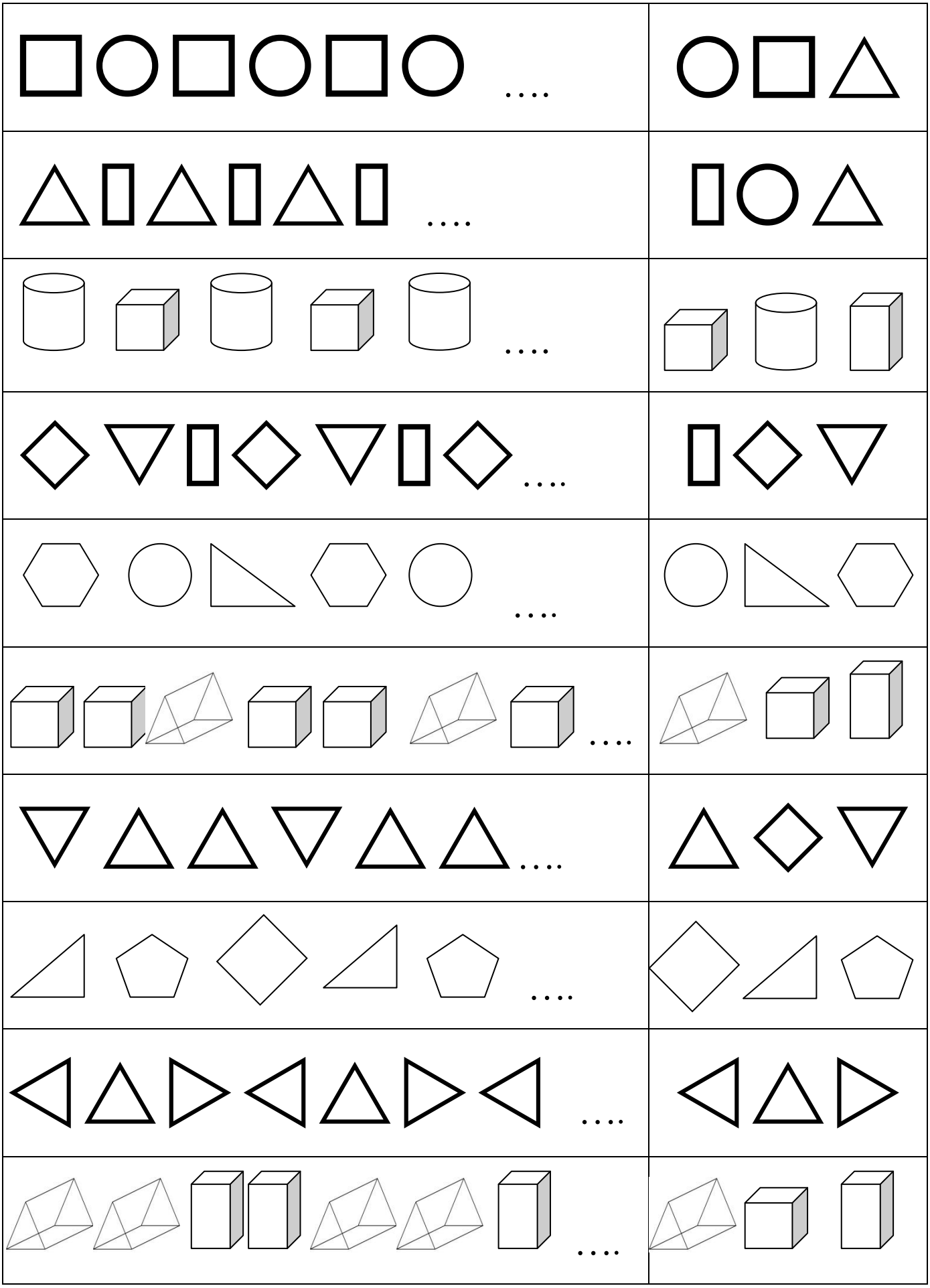

Etkinlik : Aşağıdaki örüntülerde örüntü kuralını bulup sıradaki şekli boyayalım.

2.

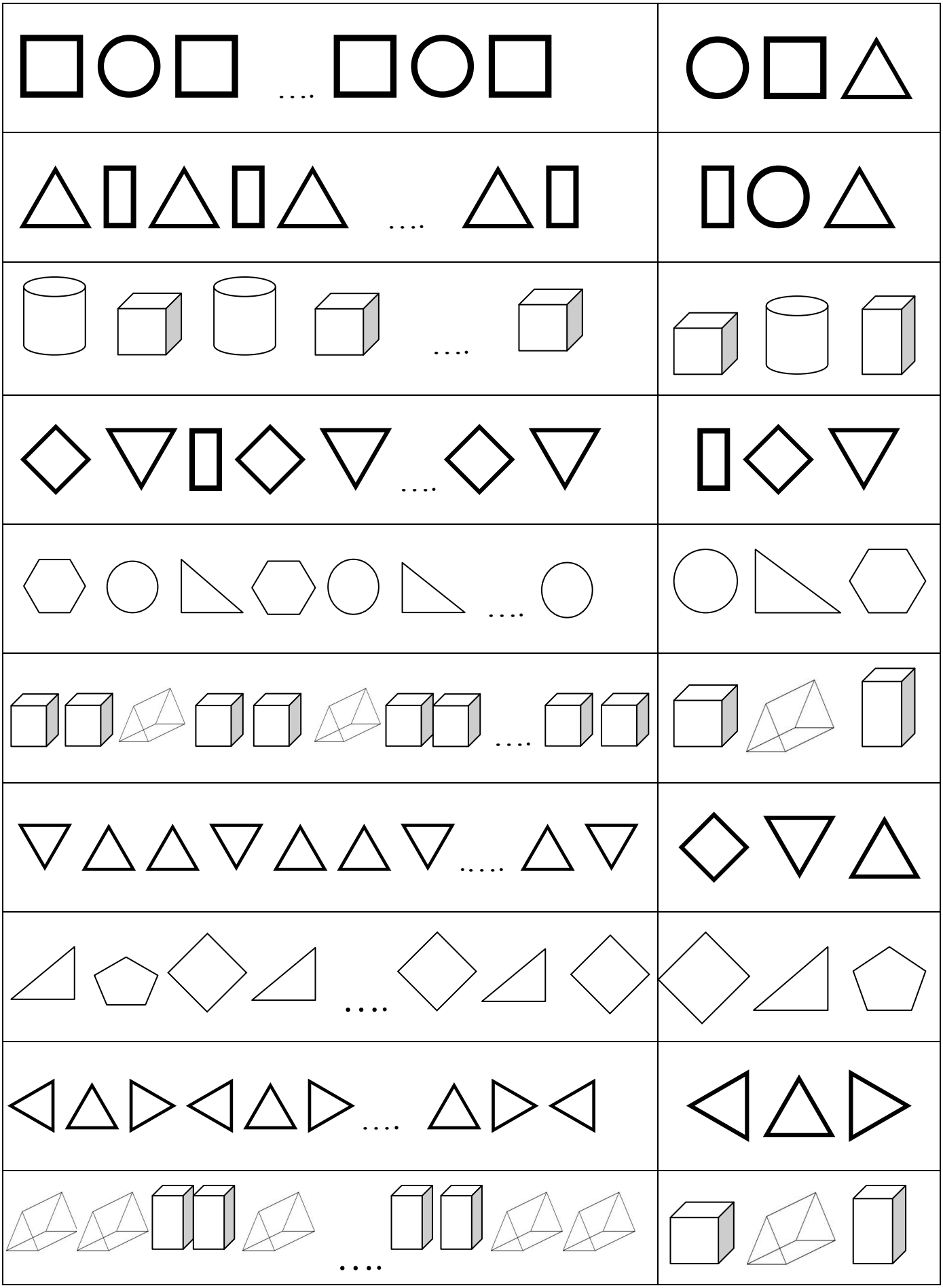

Etkinlik : Aşağıdaki örüntülerde arada verilmeyen şekli bulup hangisi olduğunu boyayalım.