75. YIL İLKOKULU 1.SINIFLAR MATEMATİK ÇALIŞMA KAĞIDI-7

1 . Aşağıdaki kutucukların içindeki dairelerden altlarında belirtilen sayı kadarını boyayınız.

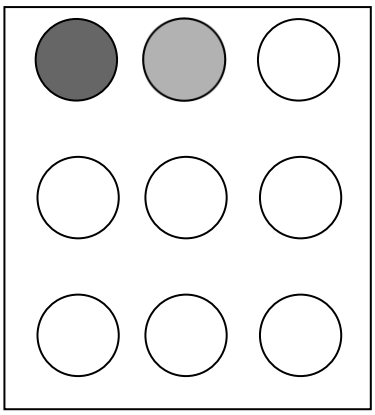

2

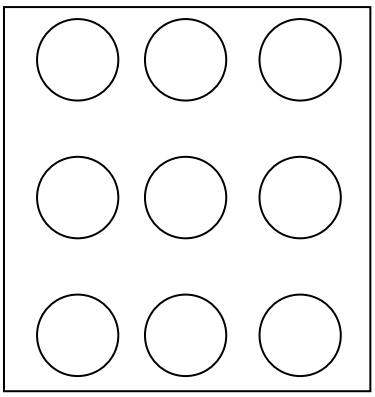

8

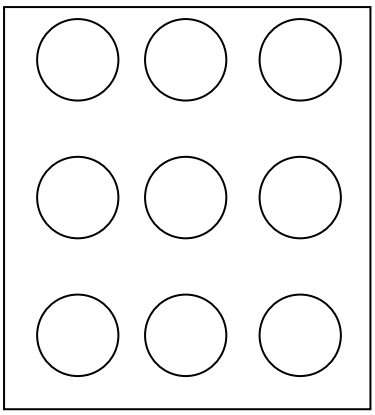

6

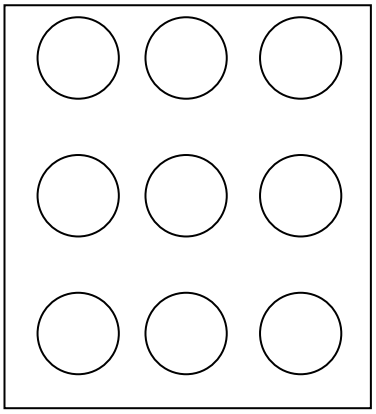

9

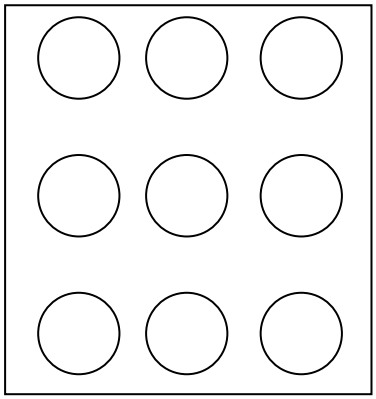

7

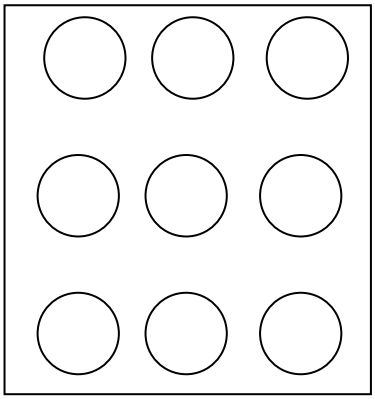

5

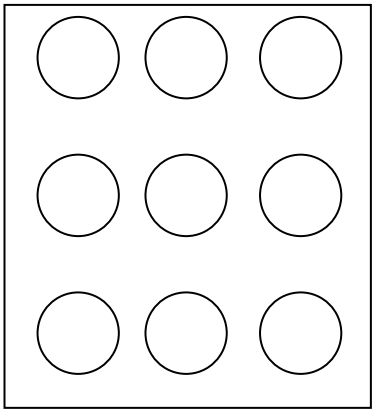

3

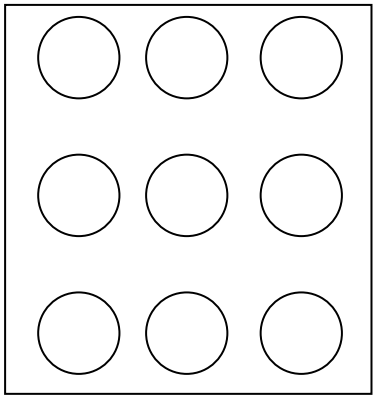

4

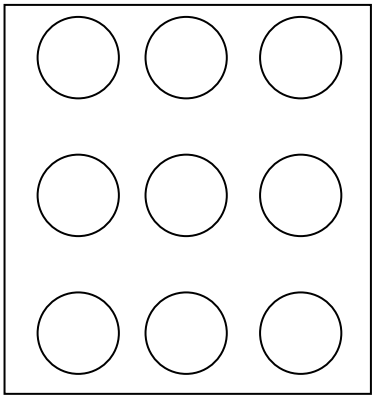

1

Fatih Mehmet ÖVEÇ