1 SINIF MATEMATİK DERSİ ETKİNLİKLERİ

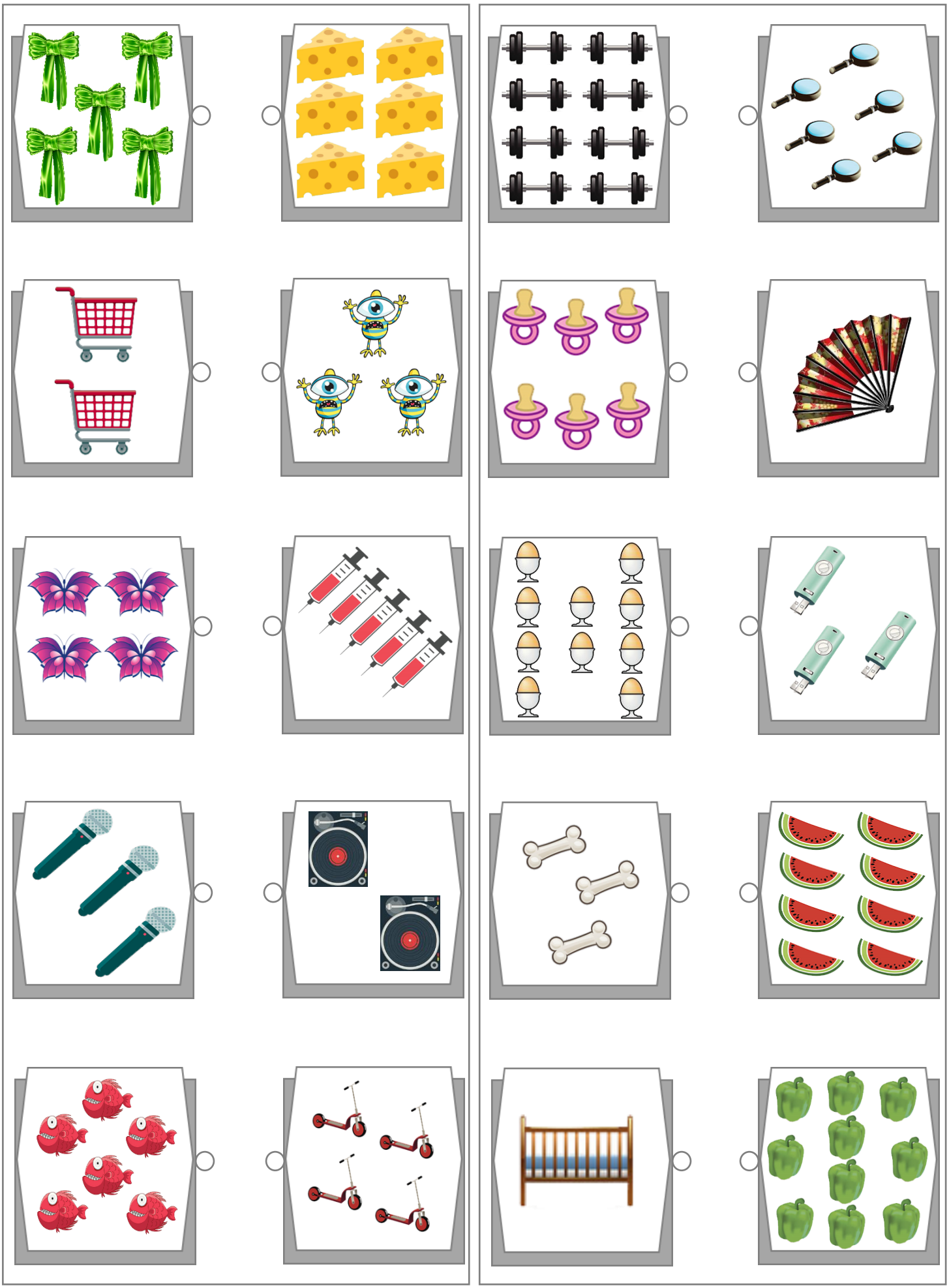

Aynı sayıda olan varlık gruplarını eşleştirerek gösterelim.

Adı Soyadı: .....

Sınıfı: ... / ...

NURHAN UZI